Name Date

# CORRECT THE TIME TO 5 MINUTES SHEET 2

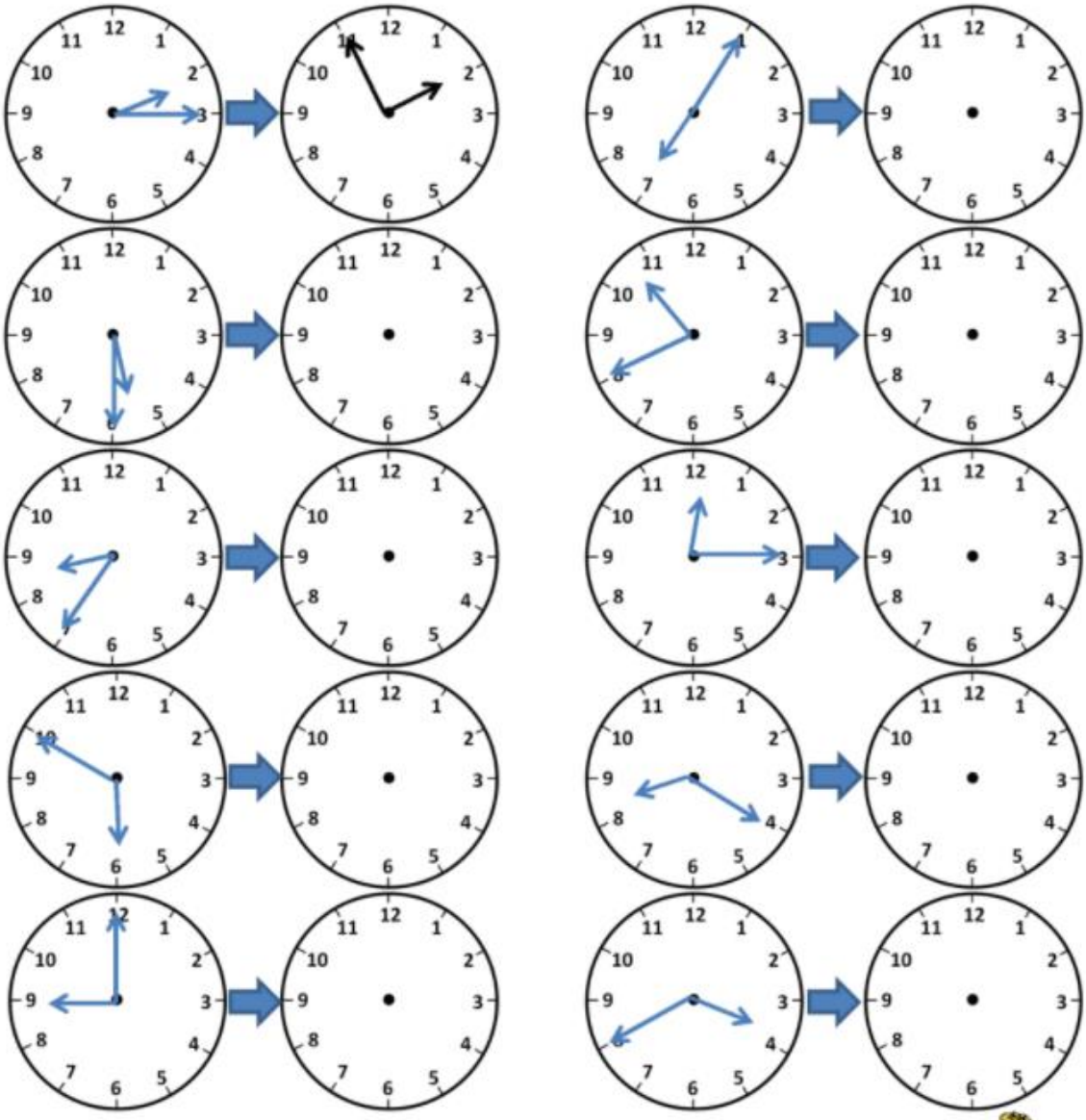

Each of the clocks is 20 minutes fast. Draw the correct times on each of the clocks. The first one is done for you.

Free Math Sheets, Math Games and Math Help
MATH-SALAMANDERS.COM