Name Date

TELLING THE TIME TO 5 MINUTES SHEET 2

Write the correct time underneath each clock. The first one has been done for you.

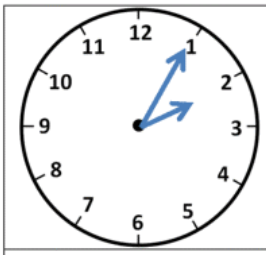	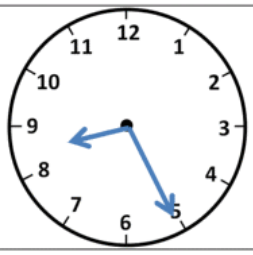	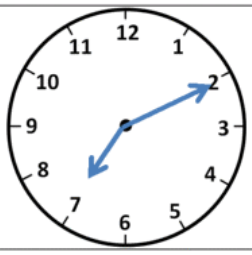	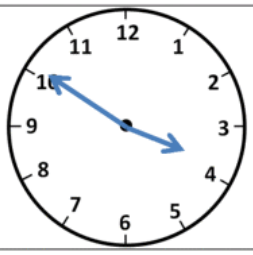
2:05			
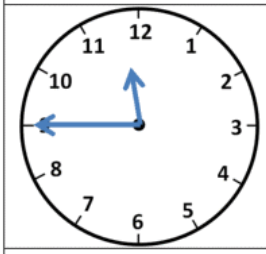	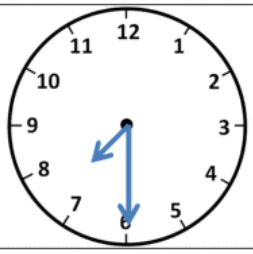	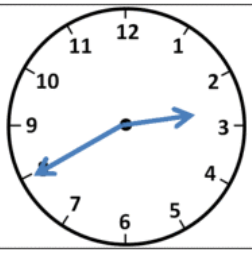	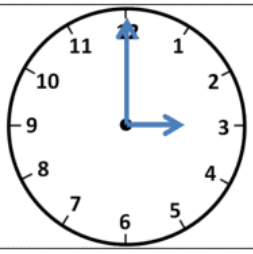
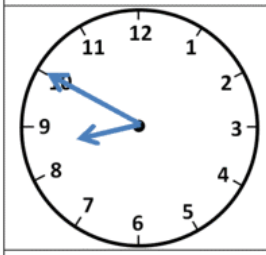	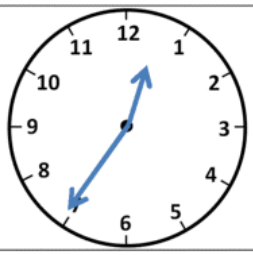	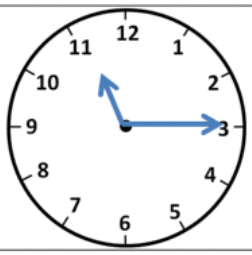	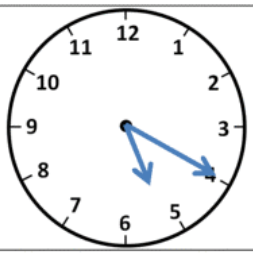
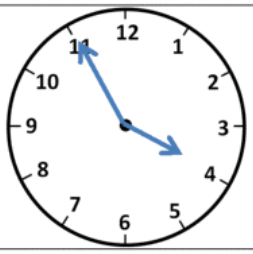	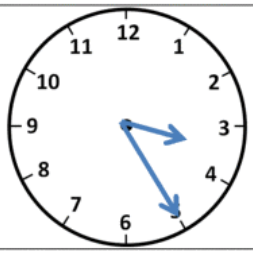	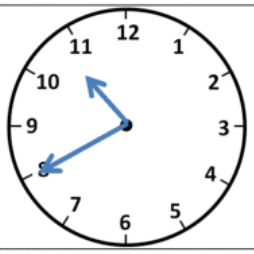	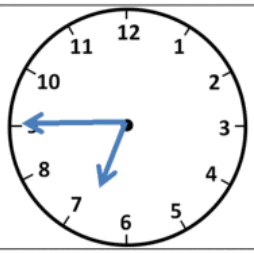

Free Math Sheets, Math Games and Math Help
MATH-SALAMANDERS.COM